Discovery
EXPLORE YOUR WORLD

Discovery SCHOOL SUPER LEAGUE SEASON 2 BYJU'S

Powered by BYJU'S The Learning App

Question Paper (A) **Class (4,5 & 6)**

No. of Questions : 20 **Time : 40 Minutes**
Marks for each correct Answer : 4

1.

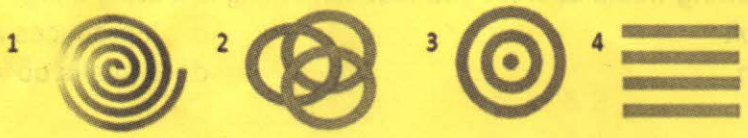

Which image is created in one stretch without lifting the pen while making it?

a. 1 b. 2 c. 3 d. 4

2.

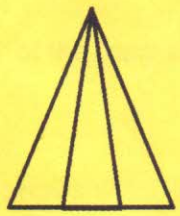

How many triangles are there in the following figure?

a. 3 b. 4 c. 5 d. 6

3. Which analogy matches best to the relation given below?

War : Destruction

a. Flood: Drought
b. Fire: Burn
c. Water: Thirst
d. Food: Hunger

4. Out of the given options, pick the odd one out.
a. Cricket
b. Hokey
c. Cycling
d. Football

5. Amelia's pencil is $\frac{12}{100}$ of a meter long. What is the length, in meters, of Amelia's pencilwritten as a decimal?

a. 0.12
b. 1.02
c. 0.0012
d. 1.200

6. Add.46,911 + 653,092
a. 699,903
b. 700,003
c. 913,203
d. 1,122,202

7. Lily is going to give away all the pieces of candy in a bag. She can give an equal number of pieces of candy to 5, 3, or 2 people. Which number of pieces of candy could be in Lily's bag?
   a. 12 b. 20 c. 30 d. 45

8. Use the equation below to answer the question.
   $14 \times 3 = 42$
   Which statement correctly interprets the expression?
   a. 14 is 3 more than 42.
   b. 42 is 14 more than 3.
   c. 14 is 3 times as many as 42.
   d. 42 is 3 times as many as 14.

9. Which of the following would best tell you that something is a living thing?
   a. It feels soft
   b. It is green
   c. It produces an offspring
   d. It soaks up water

10. Rahul needs to collect 2.5kg of Tomatoes, 250g of potatoes, 0.6kg of cucumbers and 1250g of onions for a family dinner. What is the total weight of the vegetables he has to bring home?
   a. 4.9 kg
   b. 5000 g
   c. 4800 g
   d. 4.6 kg

11.

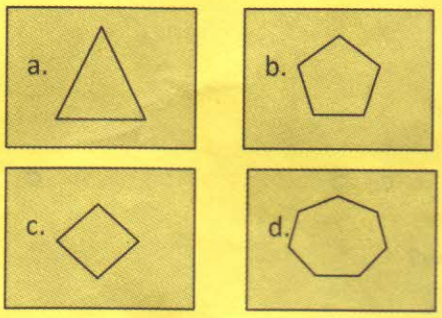

Find the odd one out.

12.

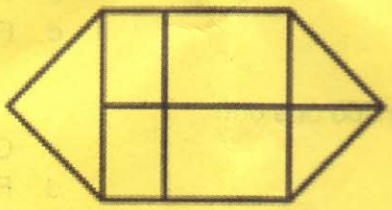

How many rectangles are there in the given figure?

   a. 10
   b. 9
   c. 8
   d. 7

13.

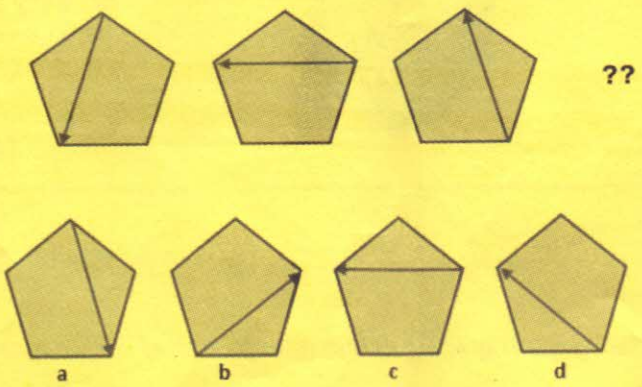

Choose the most appropriate option that can replace the question mark.

14. 19/6 is a number between _____.
    a. 2 & 3
    b. 6 & 7
    c. 1 & 2
    d. 3 & 4

15. When you eat sugarcane, which part of it are you actually eating?
    a. Fruit
    b. Root
    c. Stem
    d. Grains

16. Identify the ascending order of the magnitudes of length.
    a. m, km, mm
    b. cm, m, mm
    c. mm, m, km
    d. cm, km, m

17. Which of these substances shows solubility in water?
    a. Sand
    b. Salt
    c. Chalk
    d. Iron pieces

18. How many radii can be drawn in a circle?
    a. 1
    b. 2
    c. 20
    d. Infinite

19. What is the Hindu-Arabic numeral for XXXIX?
    a. 29
    b. 39
    c. 41
    d. 50

20. Find the incorrect statement from the following (the expressions are written in Roman Numerals).
    a. C - X = XC
    b. XI - IX = XX
    c. DC - C = D
    d. LXI - LIX = II